Comparing Circulatory Systems

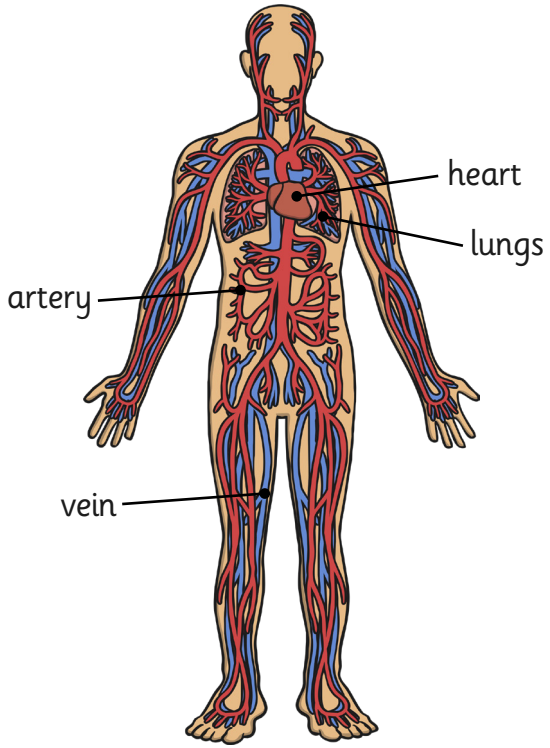

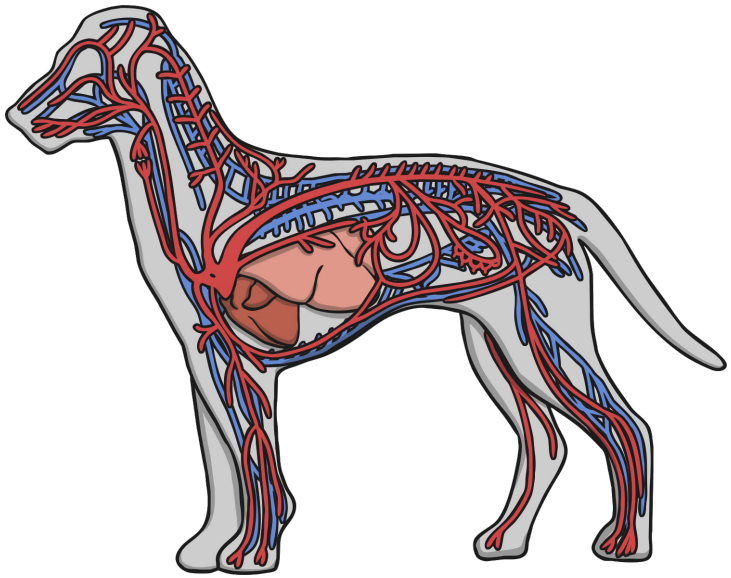

Label the heart, lungs and blood vessels (you only need to identify one of the blood vessels not all) above.

Compare the circulatory systems of the human and the dog:

What is the same?

What is different?

Comparing Circulatory Systems

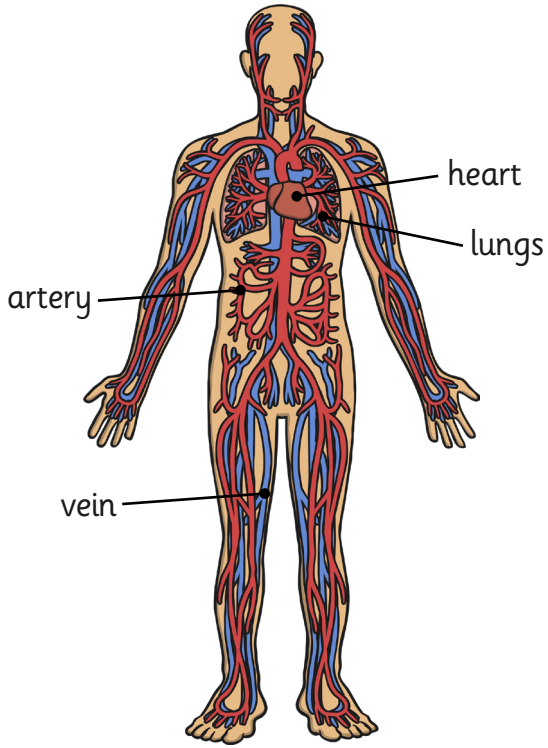

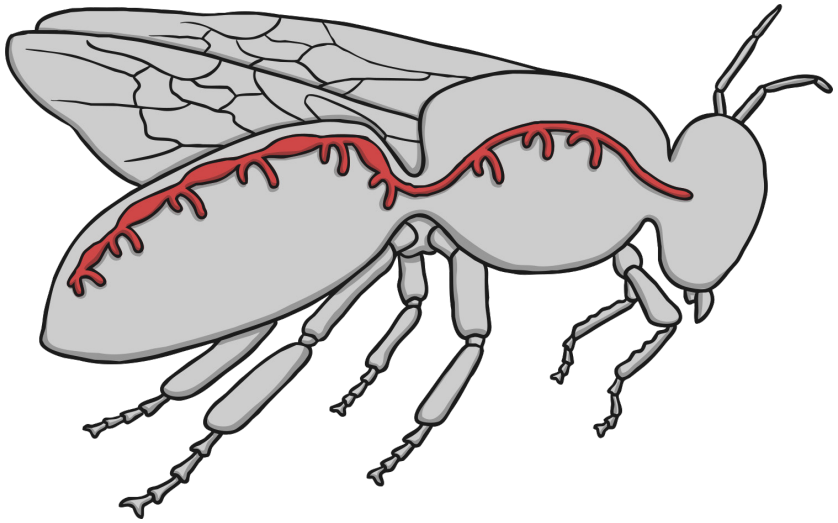

Compare the circulatory systems of the human and the bee:

What is the same?

What is different?

Comparing Circulatory Systems

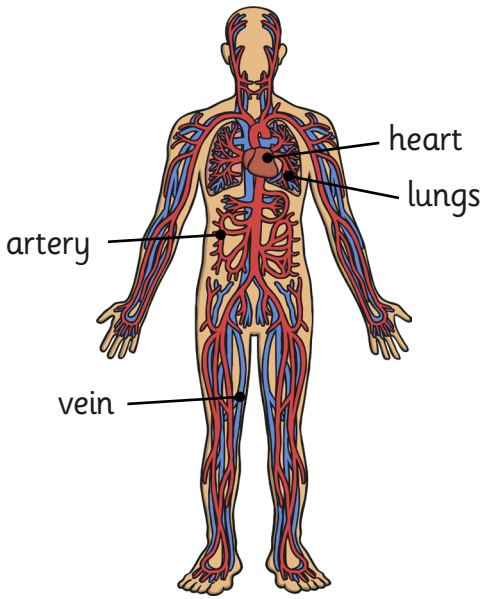

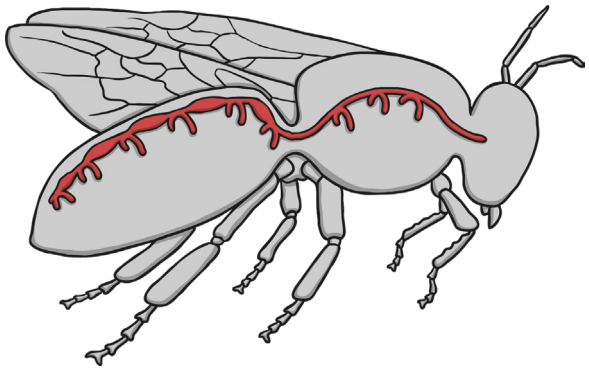

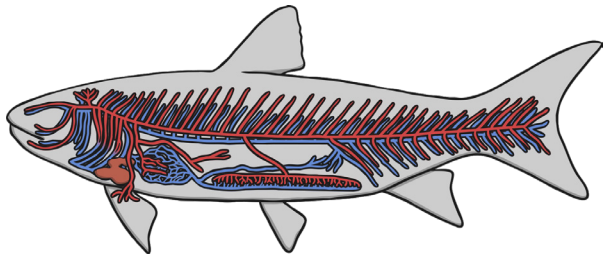

Compare the circulatory systems:

How are they similar?

How are they different?