Parts of the Circulatory System

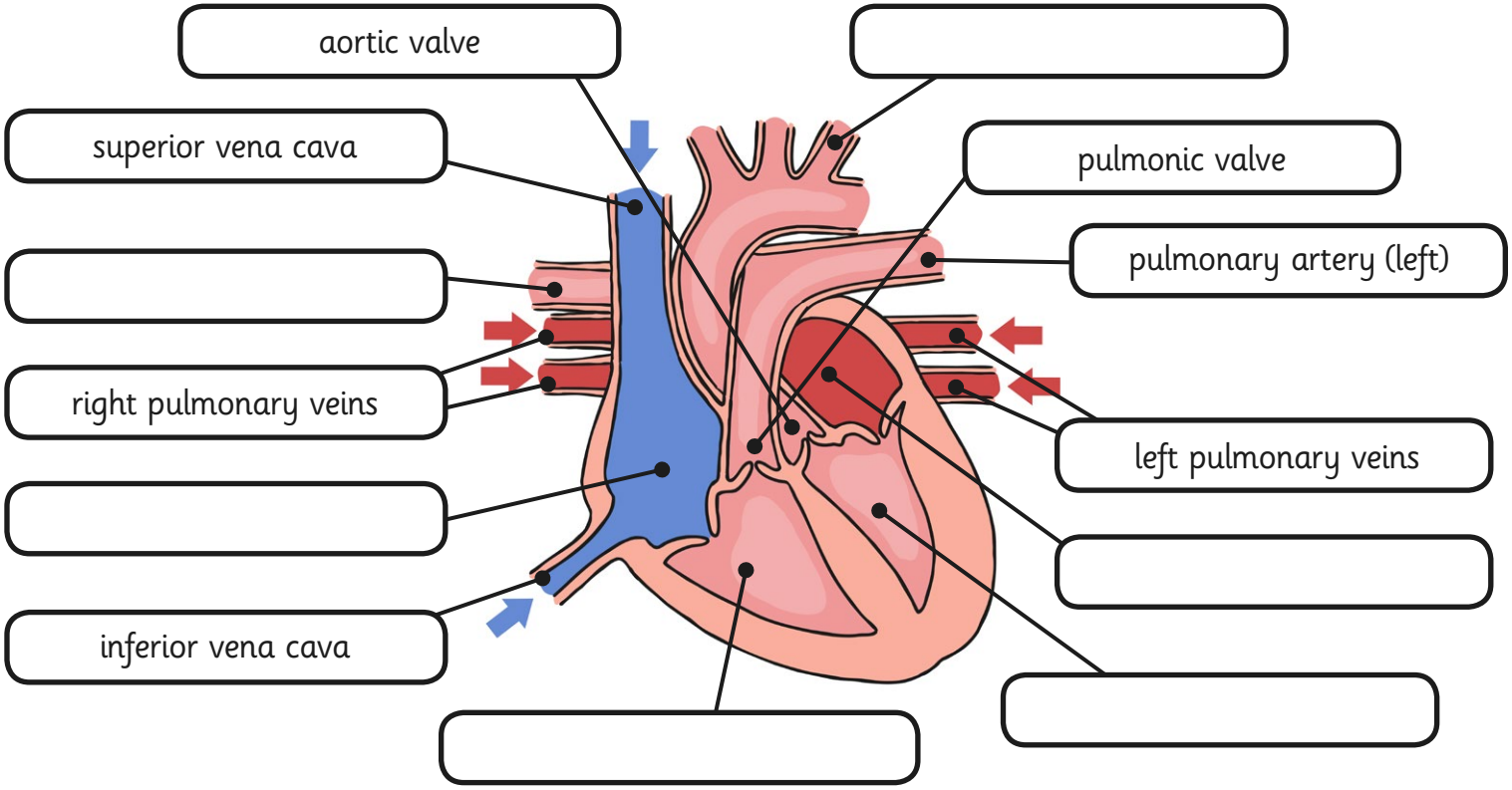

Label the heart diagram using the key words. Some parts have been labelled for you

Key Words: aorta, right atrium, left ventricle, pulmonary artery (right), left atrium, right ventricle

Parts of the Circulatory System

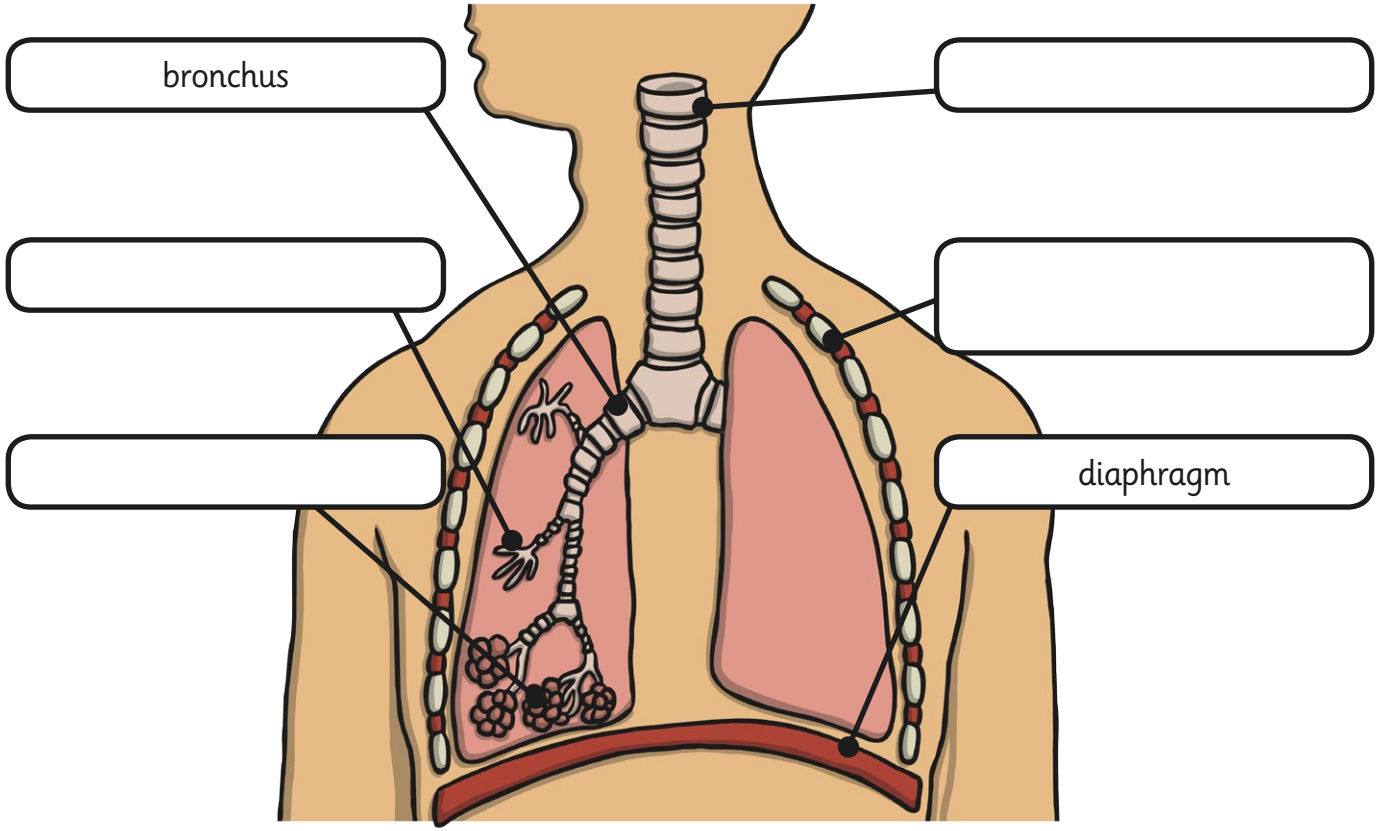

Label the lung diagram using the key words. Some parts have been labelled for you.

Key Words: diaphragm, trachea, bronchiole, air sacs (alveoli), bronchus, intercostal muscles and ribs

Parts of the Circulatory System

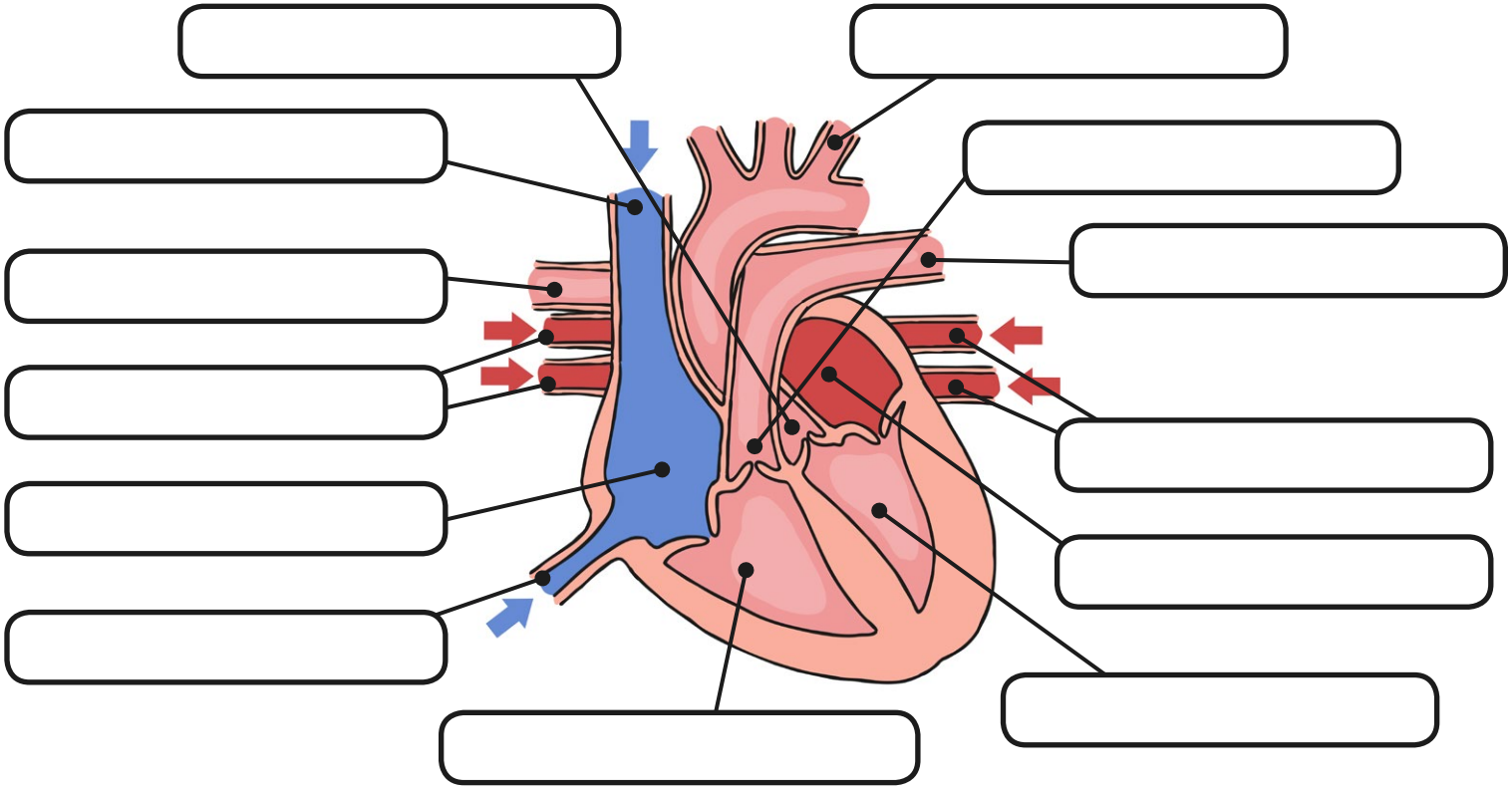

Label the heart diagram using the key words.

Key Words: aorta, right atrium, left ventricle, pulmonary artery (right), left atrium, right ventricle, right pulmonary veins, pulmonary artery (left), left pulmonary veins, superior vena cava, inferior vena cava, pulmonic vein, aortic valve.

Parts of the Circulatory System

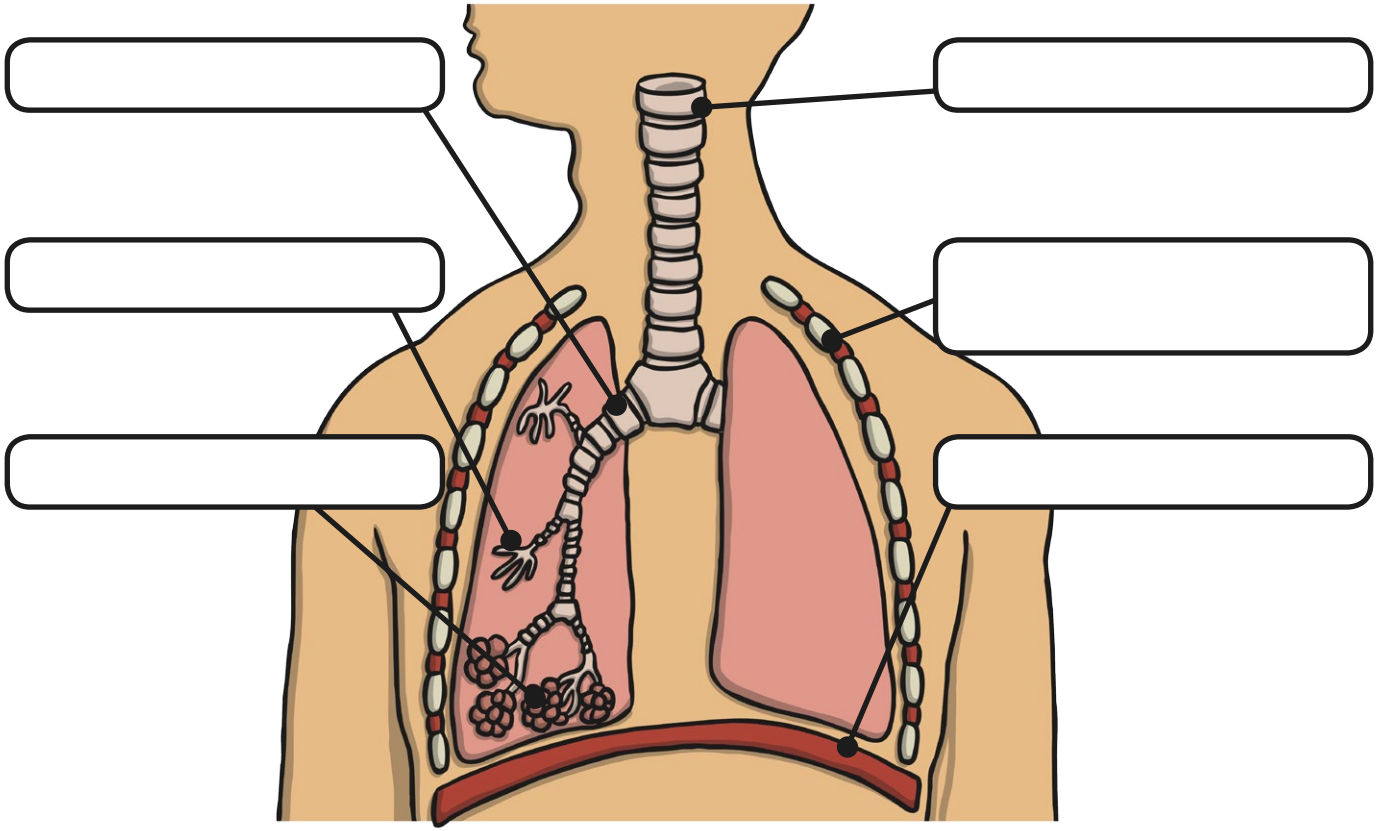

Label the lung diagram using the key words.

Key Words: trachea, bronchiole, air sacs (alveoli), intercostal muscles and ribs

Parts of the Circulatory System

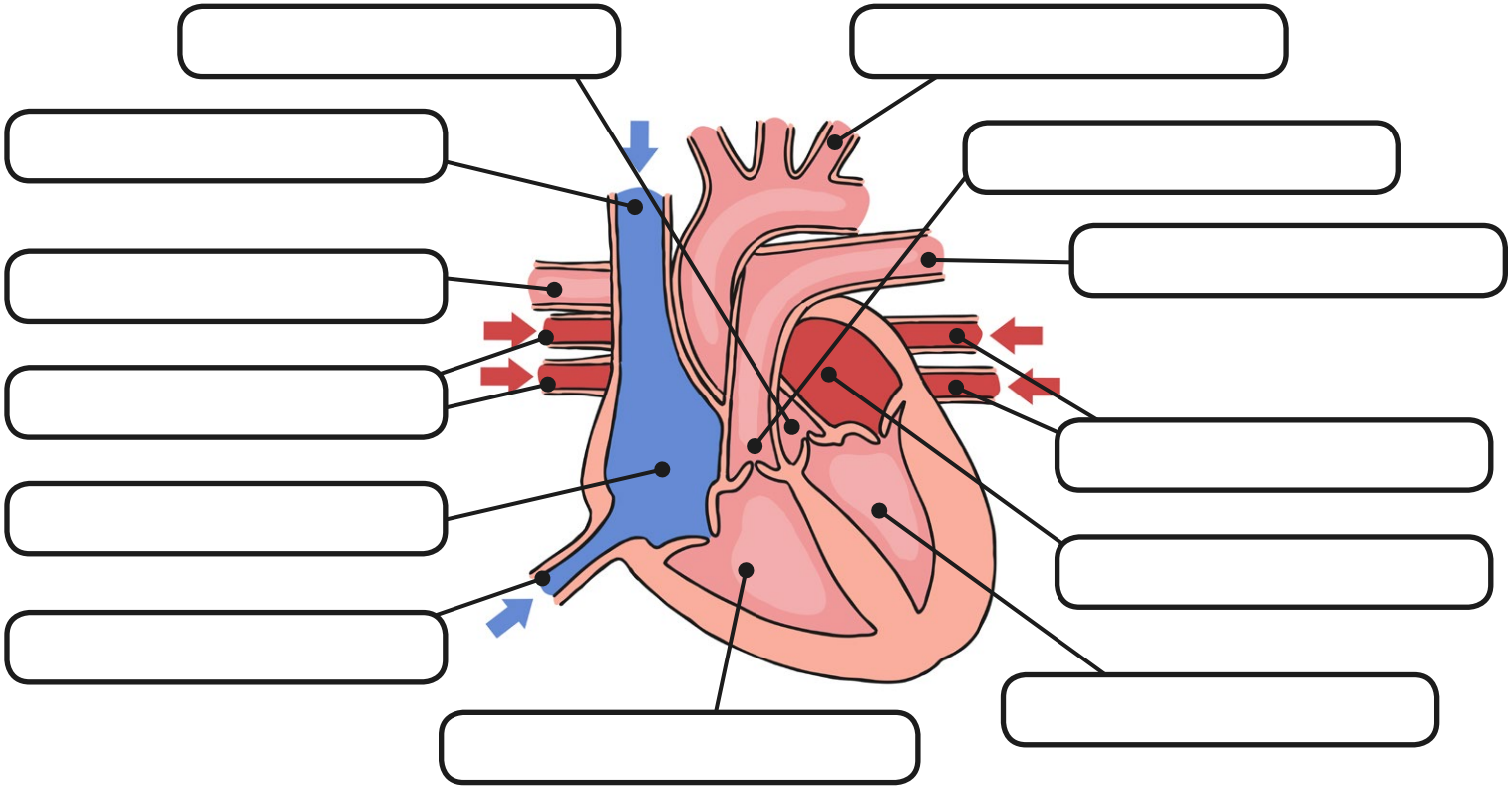

Label the heart diagram using the key words.

Key Words: aorta, right atrium, left ventricle, pulmonary artery (right), left atrium, right ventricle, right pulmonary veins, pulmonary artery (left), left pulmonary veins, superior vena cava, inferior vena cava, pulmonic vein, aortic valve.

Parts of the Circulatory System

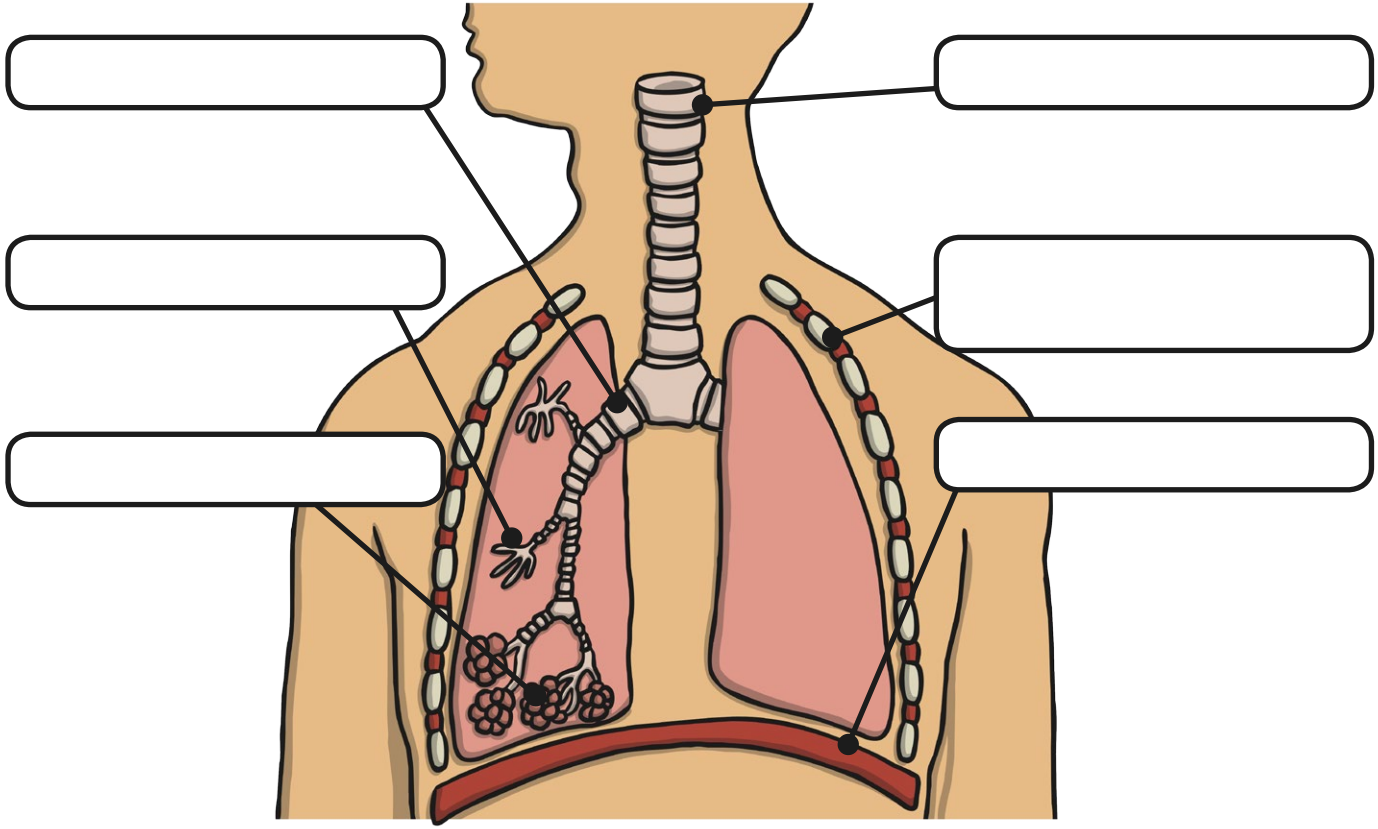

Label the lung diagram using the key words.

Key Words: diaphragm, trachea, bronchiole, air sacs (alveoli), bronchus, intercostal muscles and ribs

What are the functions of the parts of the circulatory system?

The function of the heart is

The function of the lungs is

The function of the blood vessel is