Year 6

Independent Maths & English Work Booklet

1

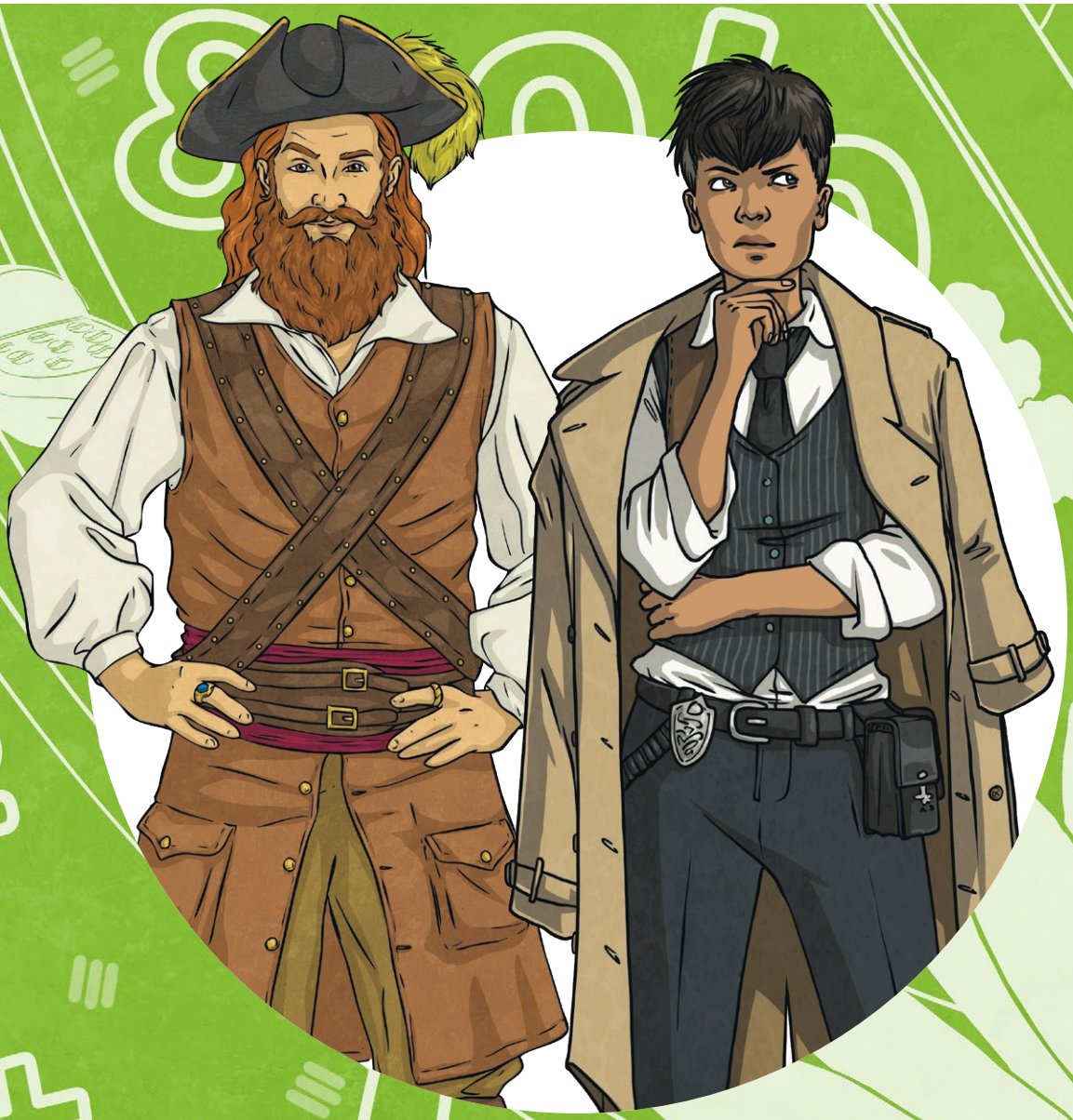

twinkl
visit twinkl.com

Pirate-Themed Mental Calculations Code Breaker

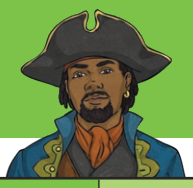

Use the code breaker to reveal the pirate-themed words.
Find the words you reveal in the word search.

a	b	c	d	e	f	g	h	i	j	k	l	m
121	642	125	8	12	11	16	22	216	48	49	36	603

n	o	p	q	r	s	t	u	v	w	x	y	z
7044	872	14	42	7704	27	84	100	27	64	120	66	144

	Answer	Letter
64 200 ÷ 100		
10^2		
0.125 × 1000		
5^3		
$\frac{11}{12}$ of 132		
15184 – 8140		
$\frac{3}{7}$ of 28		
$\frac{2}{11}$ of 66		
4052 + 3652		

1400 ÷ 10^2		
6^2		
0.121 × 10^3		
8140 - 1096		
7^2		

3^3		
8053 - 7932		
6^3		
4 × 3^2		

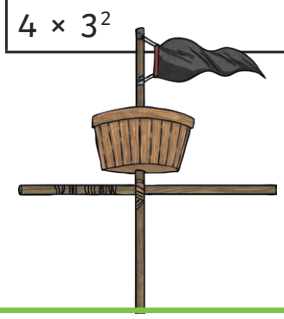

	Answer	Letter
$\frac{7}{12}$ of 24		
11^2		
36 357 - 28 653		
6992 + 712		
25 652 - 24 780		
$\frac{7}{12}$ of 144		

5184 - 5059		
1.21 × 10^2		
$\frac{2}{5}$ of 35		
0.084 × 1000		
11^2		
21600 ÷ 100		
7.044 × 10^3		

5^3		
10^2		
0.84 × 100		
6^2		
$\frac{11}{100}$ of 1100		
3^3		
$\frac{3}{8}$ of 72		

visit twinkl.com

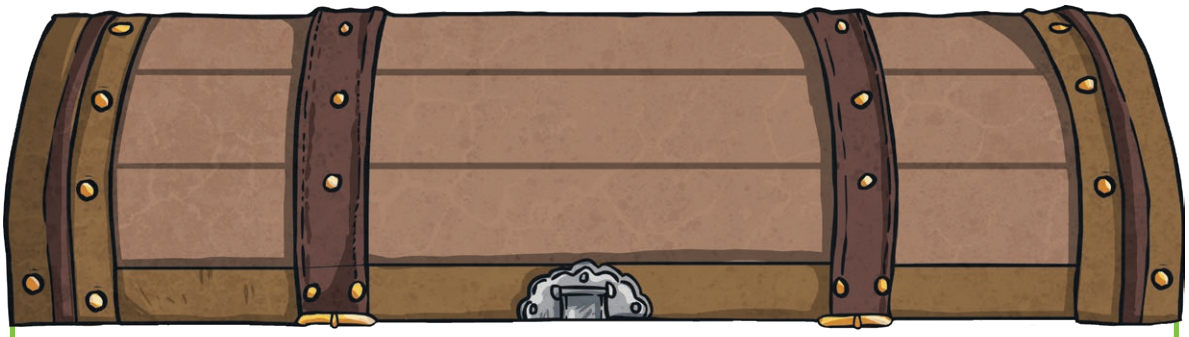

p	a	r	o	t	f	g	h	i	j	k	l
m	n	p	p	q	r	s	t	u	p	w	x
y	z	a	l	c	c	u	t	l	a	s	s
k	l	b	n	a	p	q	r	s	r	u	v
w	x	y	u	a	n	c	d	e	r	g	h
s	j	k	l	c	n	k	p	q	o	s	t
n	v	w	x	y	c	s	b	c	t	e	f
a	h	i	j	k	l	a	n	o	p	q	r
i	s	u	v	w	x	i	n	a	b	c	d
l	f	a	h	i	j	l	l	e	n	o	p
q	c	a	p	t	a	i	n	y	e	a	b
c	d	e	f	g	h	i	j	k	l	r	n

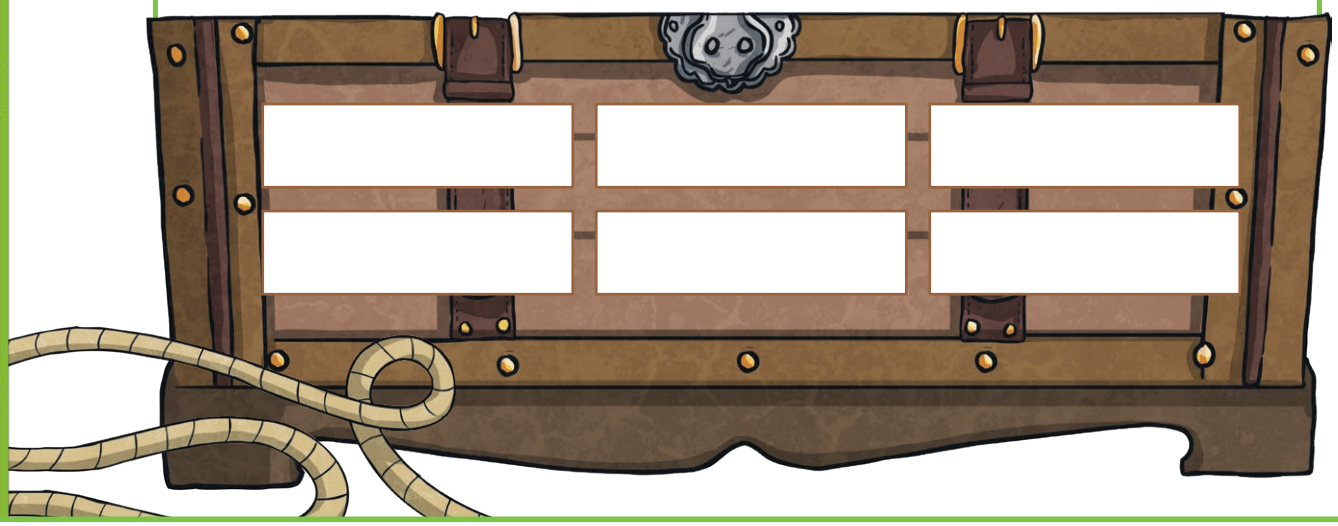

visit twinkl.com

Maths Activity Mat

Section 1

Order the following numbers from the smallest to largest:

1 101 011 1 110 101 1 100 111 1 010 011

Section 2

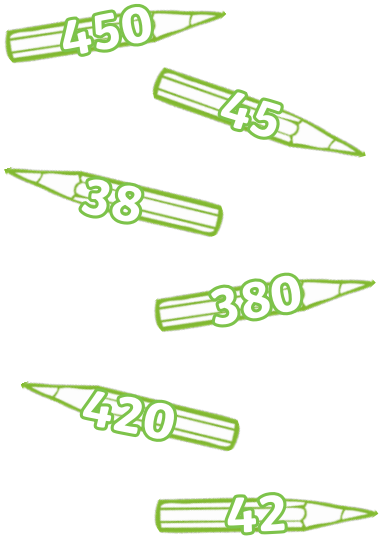

Four classes share 3 boxes of 500 pencils. Circle the amount which is a good estimate of how many pencils each class will have.

Section 3

Calculate:

0.9 x 100 = _____

0.4 x 100 = _____

0.7 x 100 = _____

Section 4

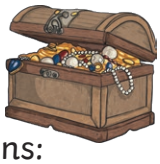

Simplify the following fractions:

$\frac{8}{12}$ = ☐ $\frac{15}{25}$ = ☐

Section 5

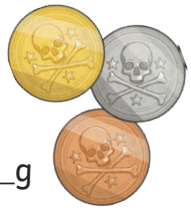

Calculate:

0.2kg = _____g

1490g = _____kg

1.2kg = _____g

Section 6

A box holds six eggs. There are 532 eggs. How many full boxes will there be?

☐

Section 7

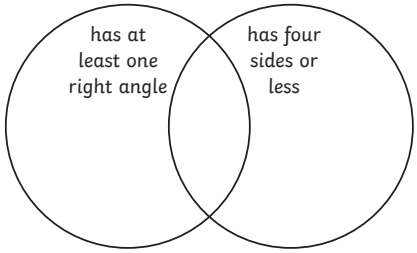

Draw two shapes that will go into each area of this Venn Diagram, including outside the circles.

Section 8

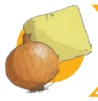

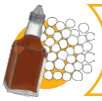

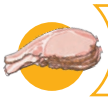

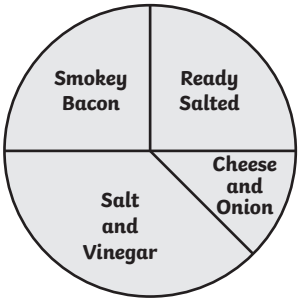

Class **A** researched children's favourite flavour of crisps. They presented the results in a pie chart.

Eight children chose Ready Salted as their favourite. How many children chose Cheese and Onion, Salt and Vinegar and Smokey Bacon?

visit twinkl.com

Pirate Flags

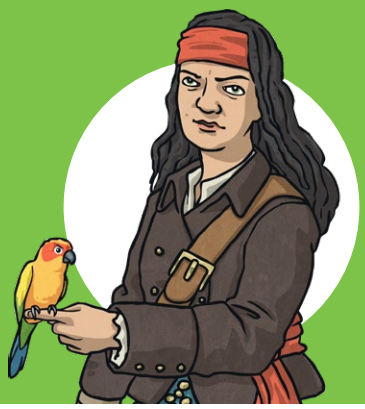

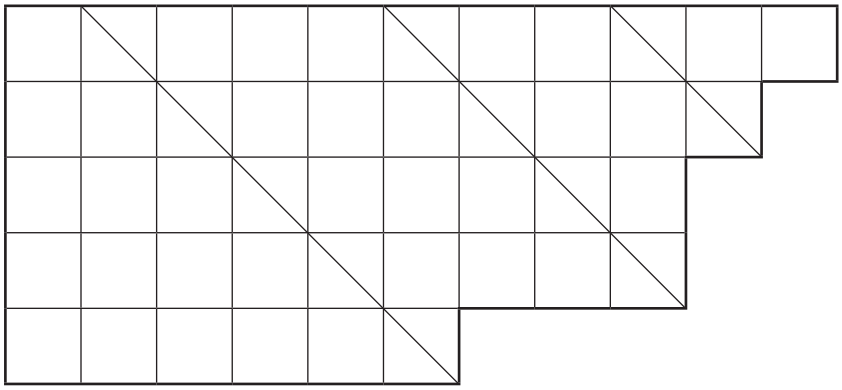

These flags have been designed on cm square grids.

- What is the area of each flag?
- What is the perimeter of each flag?

Colour in the flags according to the fractions.

Red = $\frac{1}{3}$

Green = $\frac{1}{6}$

Blue = $\frac{1}{2}$

Area = _____

Perimeter = _____

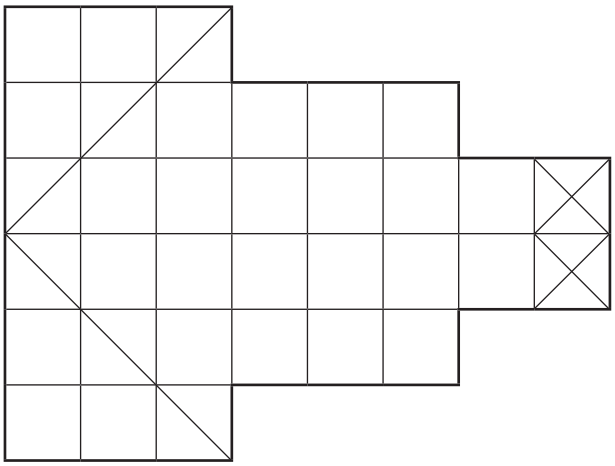

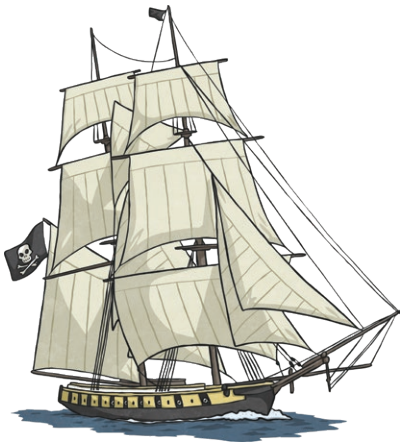

Red = $\frac{1}{4}$

Green = $\frac{1}{8}$

Blue = $\frac{1}{2}$

White = $\frac{1}{8}$

Area = _____

Perimeter = _____

visit twinkl.com

Pirate-Themed Mental Calculations Mosaic

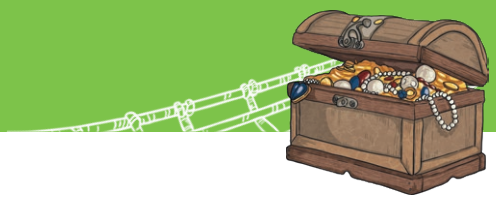

Solve the calculations to reveal the hidden picture.
Each answer has a special colour.

Mosaic 1

Red = 1000-2499	Skin colour of your choice = 2500-3999	Blue = 4000-5499	Black = 5500-6999	Brown = 7000-8499	Purple = 8500-9999

3997 + 60	4265 + 70	5488 + 60	6526 - 40	5587 - 70	7044 - 90	6071 + 80	4250 + 60	5217 + 70
5018 + 80	5444 + 90	5629 + 80	6143 - 70	6857 - 20	7033 - 80	5567 + 80	5625 + 10	4954 + 90
6146 + 80	6177 - 50	6271 - 60	6585 + 90	6927 - 60	5693 + 90	5782 + 30	5587 + 20	6748 - 40
4569 + 50	5534 - 70	2468 + 80	2956 - 70	4017 - 50	3541 + 60	2787 + 60	5413 + 20	4499 + 40
3963 + 70	2957 - 40	3016 - 50	5504 - 10	3078 + 80	5892 + 90	3520 + 40	2567 - 50	4755 + 60
4585 + 50	6971 + 50	2676 - 50	3455 - 80	3783 + 40	4037 - 90	2560 + 20	7526 + 60	4508 + 20
5206 + 20	8512 - 40	3453 + 70	2527 - 40	1999 + 60	2087 - 60	3953 + 40	7037 + 70	5408 + 90
3914 + 90	4567 + 70	6982 + 20	8501 - 50	7524 + 40	8516 - 30	8274 + 80	3990 + 20	5400 - 90
4657 + 30	8486 + 40	9945 +20	9514 - 40	8921 + 70	9254 + 60	8878 + 80	9426 - 70	5514 - 20
8498 + 70	9466 + 60	9014 - 30	8889 + 80	9998 - 90	9754 + 80	9620 - 90	9927 - 60	9694 + 90

Extra Challenge: Which of the following calculations is incorrect? Explain your reason.

4584 + 50 = 4634 8513 - 30 = 8473 4499 + 40 = 4539

visit twinkl.com

Mosaic 2

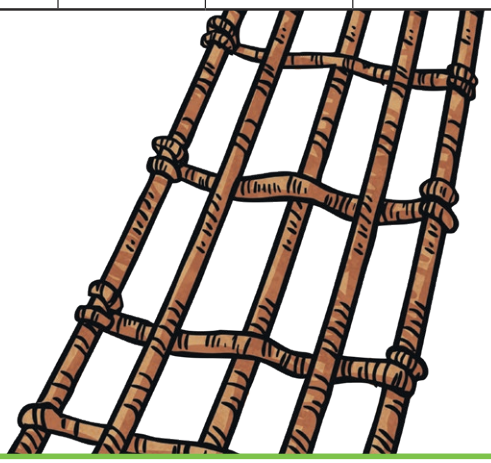

Black = 1000-2499	Brown = 2500-3999	Grey = 4000-5499	Yellow = 5500-6999	Blue = 7000-8499	Green = 8500-9999

7204 + 89	6991 + 81	4526 + 69	5217- 99	5517 - 41	8486 - 69	8539 - 91	9877 - 59	7900 - 61
7777 + 49	8526 - 61	3953 + 69	6968 + 39	4083 + 81	7278 + 99	8926 + 61	8412 + 91	9150 - 51
7826 + 69	6989 + 19	5095 + 39	7834 - 29	3993 + 79	8186 - 81	8414 - 69	2456 + 89	7412 + 81
7842 - 49	7517 + 51	8096 + 31	8278 - 39	4606 - 89	8512 - 71	6978 + 89	4012 - 71	7433 - 39
7077 + 69	8086 - 81	7522 + 71	8155 + 19	5122 + 29	7661 + 59	6994 + 49	2983 + 39	7940 - 51
7053 - 61	5486 + 69	5989 + 91	5294 + 19	4670 - 21	4525 + 19	7002 - 69	5475 + 31	7047 - 49
7007 - 81	5786 + 89	2414 + 99	3148 - 29	2991 - 49	4015 - 61	3246 + 29	5687 + 79	5621 + 41
5479 + 81	5733 + 69	3847 + 19	4001 - 59	2722 + 31	3033 + 61	2834 + 59	5555 + 81	7006 - 99
7018 - 21	5516 + 39	3456 + 21	3690 - 59	3544 - 81	4036 - 41	2544 + 61	6017 - 29	6712 - 41
5806 + 69	7044 - 49	1567 + 19	2084 - 49	2322 - 81	1568 + 61	1275 + 39	5496 + 11	7002 - 11

Extra Challenge: Are these statements true or false?

2117 + 59 > 2223 - 89

9486 + 99 < 9568 - 71

visit twinkl.com

Mosaic 3

Black= 0-2.0	White = 2.1-4.0	Blue = 4.1-6.0	Yellow = 6.1-8.0	Green = 8.1-10.0	Red = 10.1-12.0	Purple = 12.1-16.0

1.5 + 3.2	9.2 - 4.4	12.3 - 2.1	16.4 - 5.1	20.0 - 8.8	3.5 + 2.1	6.4 - 1.8	7.5 - 3.2	14.5 - 10.1
2.4 + 3.1	17.6 - 6.2	11.3 + 0.5	3.6 + 0.2	1.8 + 1.9	9.7 + 0.8	7.4 - 2.8	5.8 - 1.4	3.1 + 2.4
6.0 - 1.1	3.7 + 3.9	5.6 + 2.2	7.6 - 6.2	4.2 - 1.6	5.7 + 5.2	4.7 + 1.2	2.9 + 2.9	7.5 - 2.8
4.1 + 1.5	10.5 - 2.8	4.7 + 3.3	8.4 - 4.6	3.7 - 1.1	6.5 + 5.1	5.4 - 0.9	2.0 + 3.7	6.5 - 1.4
9.6 - 5.2	9.9 - 2.2	1.3 + 0.5	19.8 - 7.9	18.4 - 8.2	12.1 - 1.3	14.3 - 3.2	3.8 + 0.9	8.1 - 3.7
10.8 - 6.3	2.7 + 1.4	1.2 + 3.9	11.1 + 0.8	12.6 - 1.7	14.3 - 2.6	10.1 + 1.8	1.4 + 3.7	2.8 + 3.2
2.2 + 3.3	1.9 + 3.5	4.6 + 7.2	3.9 + 6.8	17.5 - 6.8	6.3 + 3.7	12.5 - 3.4	16.5 - 4.6	2.9 + 1.1
4.2 + 1.4	1.7 + 2.5	14.3 - 2.5	2.3 + 8.4	5.5 + 4.2	11.5 - 2.7	10.0 - 1.4	8.4 + 4.2	8.4 - 2.8
6.1 - 1.2	8.4 - 3.7	9.2 + 2.5	5.4 + 6.5	7.4 + 0.9	6.2 + 2.1	7.2 + 0.9	16.6 - 3.4	9.3 + 4.4
18.3 - 14.1	1.1 + 4.7	8.2 + 1.9	9.2 + 2.1	2.5 + 7.2	6.8 + 2.3	10.7 - 2.5	20.0 - 6.2	14.8 + 0.9

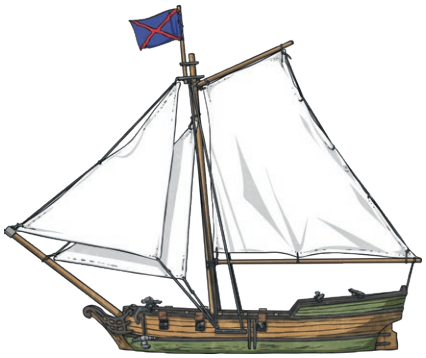

Extra Challenge: Which calculation is the odd one out? Explain your reason.

14.8 + 0.9 = 15.7 9.2 - 2.5 = 6.7 2.3 + 6.4 = 8.7 12.1 - 1.3 = 10.8

visit twinkl.com

The Mystery of the Missing Pirate Treasure

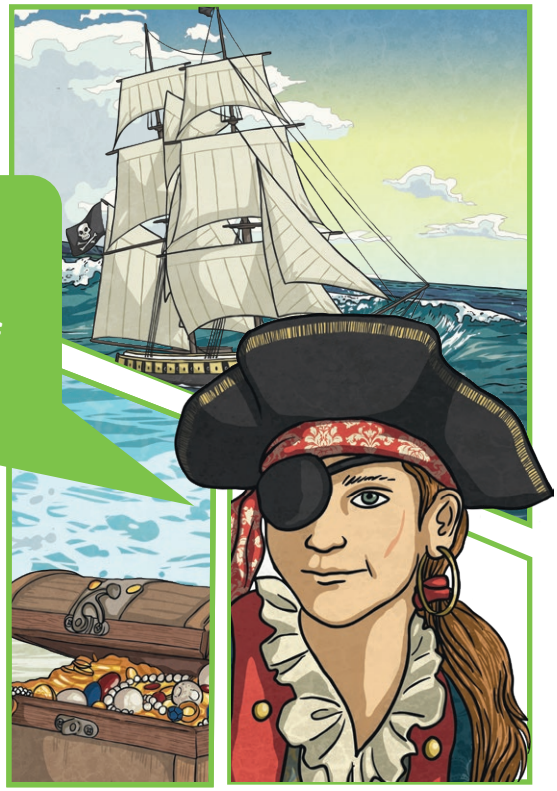

The pirates of the Jolly Jack have been searching the Caribbean for months looking for the lost treasure of the Crusty Clam.

Legend has it that the Crusty Clam was damaged in a terrible storm and washed up on an island. In its hold was said to be a treasure chest full of gold, jewels and gems.

The Jolly Jack's captain, Olly Eyepatch, has thought of nothing but finding the lost treasure of the Crusty Clam. She has spent weeks searching through old pirate books and maps trying to find out which island the legendary treasure is buried on.

Can you help Olly Eyepatch and her pirate crew to solve the clues and find out which island the legendary treasure is buried on? Good luck!

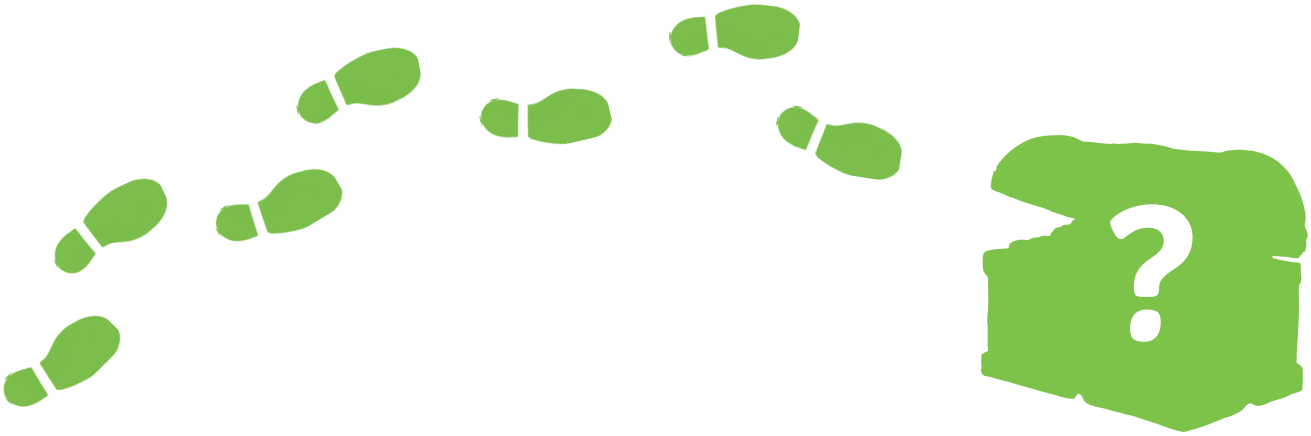

visit twinkl.com

Location	Highest point above sea level	Population	Distance	Location of the island's treasure caves
Albatross Cliffs Island	220m	17 246	251 miles	north
Barnacle Beach Island	575m	82 105	164 miles	south-west
Cutlass Creek Island	8m	6504	25 miles	north-east
Deserted Island	22m	19 995	39 miles	south-west
Fenny Bank Island	3m	11 785	156 miles	north-east
Grotto Island	314m	22 700	264 miles	east
Golden Ghost Island	307m	1687	189 miles	south-west
Helter-Skelter Island	689m	8452	65 miles	west
Kelpie Bay Island	64m	21 564	100 miles	south-east
Limpet Lookout Island	192m	8658	36 miles	south-west
Mermaid Mile Island	60m	1562	8 miles	north-west
Poison Reef Island	1m	12 092	154 miles	south
Ring of Rocks Island	218m	560	92 miles	north-west
Sinister Pool Island	562m	861	87 miles	south-east
Vulture Valley Island	258m	9027	98 miles	south-east
Whitewater Bay Island	452m	2929	58 miles	south-east

The buried treasure can be found on:

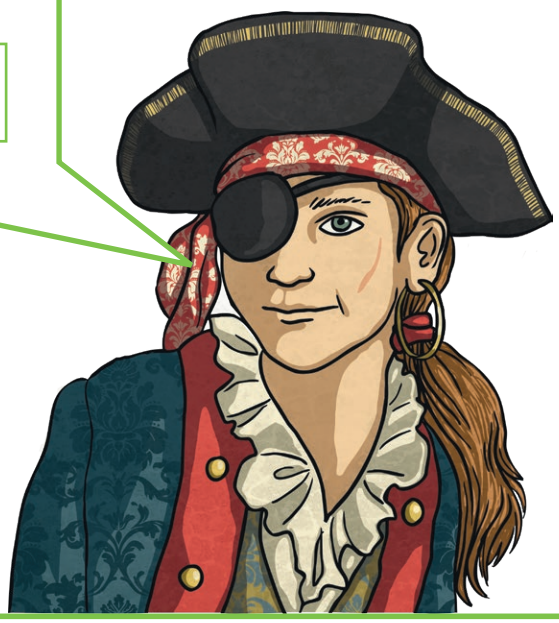

visit twinkl.com

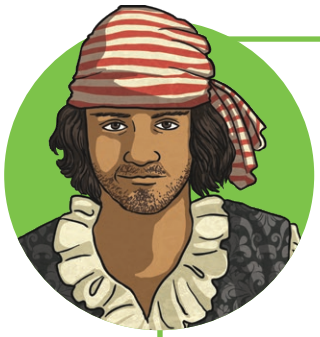

Clue 1

Check these maths calculations.
If a calculation is right, put a tick. If it is wrong, put a cross.

✓ If there are **more ticks than crosses**, the buried treasure is **more** than 150 metres above sea level.

✗ If there are **more crosses than ticks**, the buried treasure is **less** than 150 metres above sea level.

	Right ✓	Wrong ✗
32.6 - 21.52 = 11.8		
10.04 + 17.37 = 27.41		
2.3 + 1.84 + 3.07 = 6.94		
95.32 - 26.86 = 68.46		
1.257 + 15.682 = 16.939		
68.72 - 39.562 = 29.162		
15.686 + 39.868 = 55.554		
107.248 - 57.3 = 49.948		
84.732 - 69.92 = 14.64		
Total		

Clue 1 Answer:

The buried treasure is...

_____

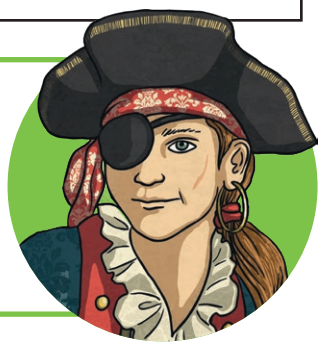

visit twinkl.com

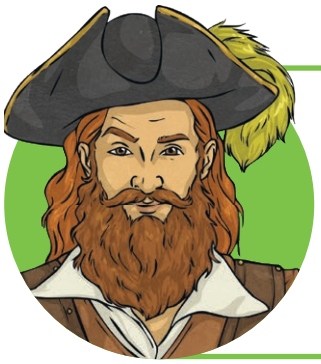

Clue 2

Use written methods of multiplication and division to solve these calculations. Colour the answers in the table below.

Re-arrange the shaded words to find the second clue.

1. 18 × 36 =	2. 756 ÷ 9 =	3. 8.2 × 12 =
4. 1024 ÷ 8 =	**5. 19 × 28 =**	**6. 65 × 92 =**

98.4 the	92.4 is more than	98.4 the	88 one thousand	540 six thousand
84 of the	532 population	640 five thousand	130 four thousand	648 island
	128 is less than	5980 ten thousand	6980 three thousand	

Clue 2 Answer:

_____

_____

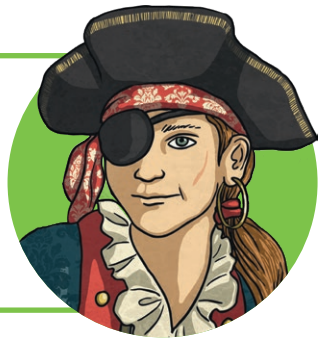

visit twinkl.com

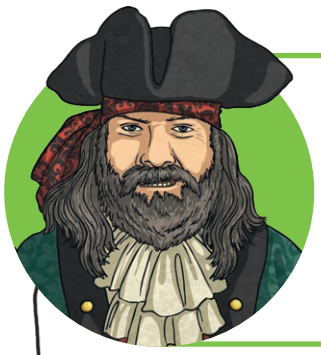

Clue 3

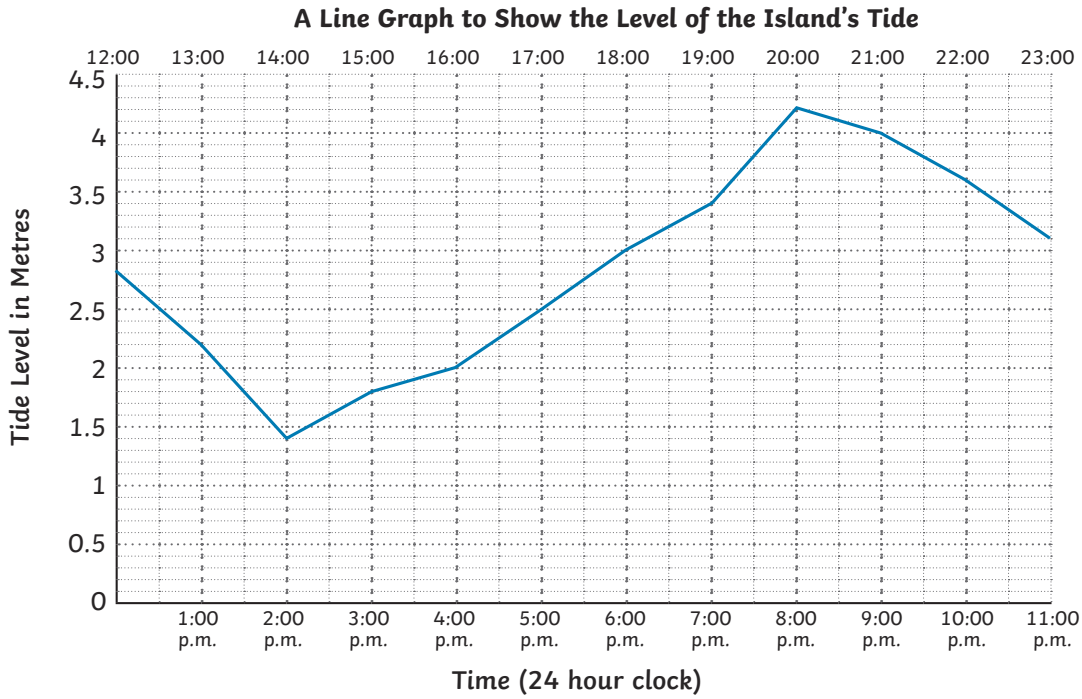

Answer the questions about the tide on the mystery treasure island. Colour the answers in the table below.

Re-arrange the shaded words to find the third clue.

1. What is the height of the tide at 3:00 p.m.?
2. How many hours did it take for the tide to change from its lowest level to its highest level?
3. What is the height of the tide at 7:00 p.m.?
4. By how many metres did the tide level change between 2:00 p.m. and 8:00 p.m.?
5. By how many metres did the tide level change between 8:00 p.m. and 11:00 p.m.?

6 hours
the

1.7 metres
is less than

1.2 metres
60 miles

1.1 metres
70 miles

5 hours
80 miles

3.4 metres
island

2.8 metres
is more than

1.8 metres
away

Clue 3 Answer:

_____

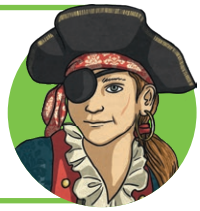

visit twinkl.com

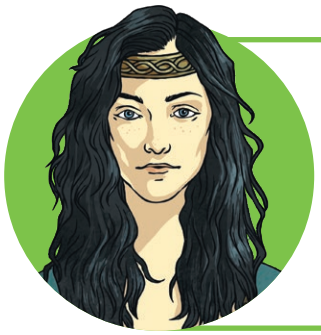

Clue 4

Order each set of numbers from smallest to largest. Take the largest number in each set and colour it in the table below.

Re-arrange the shaded words to find the final clue.

1

	2.6	1.84	1.8	1.805	2.06
Smallest	_____	_____	_____	_____	_____ Largest

2

	1.1	1.2	2.1	1.19	2.2
Smallest	_____	_____	_____	_____	_____ Largest

3

	$\frac{5}{8}$	$\frac{1}{2}$	$\frac{5}{6}$	$\frac{11}{24}$	$\frac{2}{3}$
Smallest	_____	_____	_____	_____	_____ Largest

4

	56 235	56 181	56 824	65 455	56 881
Smallest	_____	_____	_____	_____	_____ Largest

5

	56.268	562.68	5.626	56 268	5626.8
Smallest	_____	_____	_____	_____	_____ Largest

2.06 the south-west	$\frac{5}{6}$ located in	2.2 treasure caves	2.1 the north-east	2.6 island's
$\frac{2}{3}$ the south-east	56 881 the north	5626.8 the east	65 455 are	
1.84 the south	56 268 the north-west	$\frac{5}{8}$ the west		

Clue 4 Answer:

_____

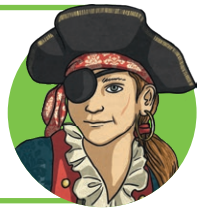

visit twinkl.com

Five Palms Hotel

Are you overdue some family fun in the sun?

If the answer is yes, choose the exclusive Five Palms Hotel for your all-inclusive family holiday.

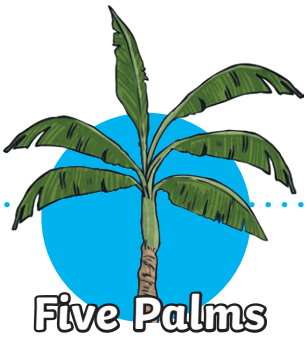

The award-winning Five Palms Hotel is one of the most modern hotels in the area with something to suit all ages. We are proud to offer three outdoor swimming pools, one indoor pool, a fully equipped gym, aquarium, tennis court, luxury spa and a fabulous outdoor theatre with family shows taking place every night. The hotel offers a range of adult activities including aqua aerobics, salsa dancing and tai chi.

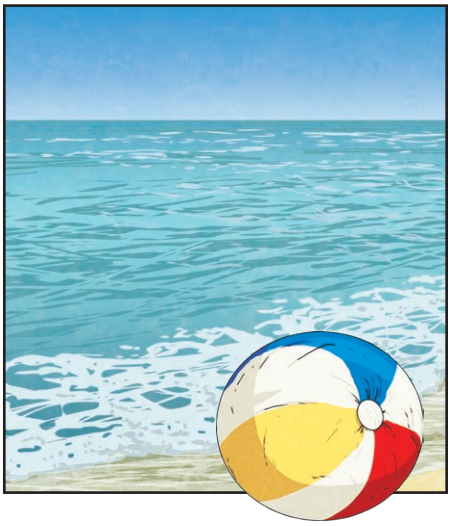

The Five Palms Hotel has three large, air-conditioned restaurants serving food to suit even the fussiest of eaters!

Kids will enjoy the huge, indoor play gym or spending time at one of our fantastic clubs: High Fivers (ages 4-7) and Five Alivers (ages 8-12), both of which run from 9am until 5pm every day, giving adults time to switch off! High Fivers activities include stories, arts and crafts, team games and drama whilst Five Alivers offers a wide range of sports, music, dancing, obstacle courses and more!

Overlooking the beach, sea views and balconies come as a standard with every beautifully appointed room, as does air-conditioning, satellite TV and an en-suite bathroom.

Our hotel is only 15 minutes away from Palms Airport and a short walk from Five Palms Old Town where you can barter with the local shop keepers while taking in the local history and stunning architecture.

visit twinkl.com

Questions

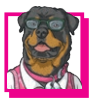

1. Copy an example of a rhetorical question that is used in the text. Why has the author used this?

_____

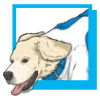

2.

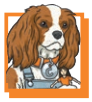

Tick true or false in the following table.

	True	False
Five Palms is an old hotel.		
The kids clubs run from 9am to 12pm.		
Satellite TV is included in all rooms.		

3. Who do you think the Five Palms Hotel would be most suitable for? Why?

_____

_____

_____

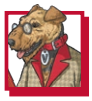

4. 'Our hotel is in a prime location...' What does the word 'prime' mean?

_____

_____

_____

visit twinkl.com

Spot Mr Whoops' Mistakes

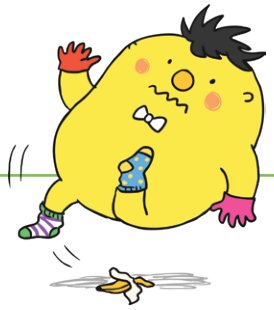

Mr Whoops is a little bit clumsy...OK, he's very clumsy! Even though he's really trying hard with his writing, he's still accidentally misspelt 13 of his Y6 key spelling words. Can you spot his mistakes?

Highlight Mr Whoops' mistakes in the passage of text.

Then correct the words at the bottom of the sheet and create a list for Mr. Whoops to practise.

Mr Whoops Wins First Prize

Last week, I entered a photography competision in my local newspaper.
I was desparate to win because the marvelous prize was some new, state-of-the-art equiptment. As a very keen amituer photographer, I was determined to win. The task was to take a photograph in my local enviroment to cumminicate the beauty and history of my hometown of Whoopsville. I decided to take a photograph of the war memorials that commemorate the brave soljers that gave their lives in battle at my local cematary.
My first attempt at getting a picture was disastrious because I got caught up in an agressive thunder and lighting storm. But once the rain had ceased, I managed to get an excellant shot of a gravestone surrounded in poppies with a glorious sunny backdrop.
They must have loved it - I won first prize!

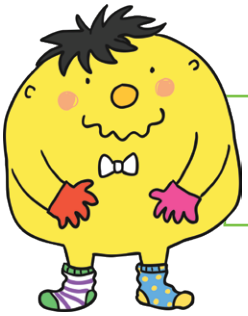

Mr. Whoops needs to practise these words:

_____	_____	_____
_____	_____	_____
_____	_____	_____
_____	_____	_____
	_____	

Thanks for your help! I'll get practising these words if only I could find where I'd left my pencil!

visit twinkl.com

Quick Write: Space

Name It

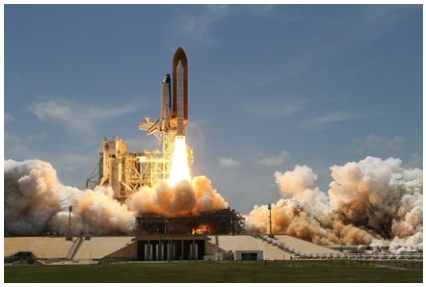

Give this photograph a title.

_____

Quote it

Write one line of correctly punctuated speech from a spectator in the crowd.

_____

Collecting Vocabulary

Write down six ambitious words to describe this picture.

Give Your Opinion

Would you like to travel into space? Give a reason for your answer that includes the word 'as'.

_____

_____

_____

Quick Questions

1. Why do you think that there are no people in this photograph?

_____

_____

_____

2. How often do you think events like this occur? Explain your answer.

_____

_____

_____

_____

_____

3. What might newspaper headlines have said the next day?

_____

_____

_____

Opening Lines

Write the opening to a story based on the photograph.

_____

_____

visit twinkl.com

Second World War
Word Search

s	h	e	l	t	r	v	d	a	y	t	b	e	v	e
a	n	d	e	r	s	o	n	s	h	e	l	t	e	r
r	e	m	b	r	h	l	i	b	l	c	a	k	d	a
h	c	h	u	r	c	h	i	l	l	l	c	p	a	t
l	a	t	m	e	n	t	e	s	t	v	k	e	y	i
a	l	l	o	t	m	e	n	t	s	t	o	v	a	o
y	l	m	b	e	r	e	v	a	d	y	u	a	s	n
s	i	c	r	i	e	v	a	c	u	a	t	e	d	i
r	e	m	e	m	b	r	a	n	c	e	d	a	y	n
s	s	k	c	o	n	s	c	r	i	p	t	e	d	g

1. At the start of the Second World War, France and Poland were Great Britain's a_____ .
2. Victory in Europe Day is otherwise known as V____ _____.
3. R_____ was the limiting of food, clothing and petrol.
4. People turned their gardens into a _____ to grow their own vegetables.
5. Men between 18 and 41 years old were c_____ to fight.
6. Children were e_____ from cities to the countryside.
7. Windston C_____ became Prime Minister in 1940.
8. People wear poppies on R_____ _____.
9. One type of air raid shelter was called an a_____.
10. The time of night when everyone had to cover their windows and doors was known as a b_____.

visit twinkl.com

The Missing Emojis:

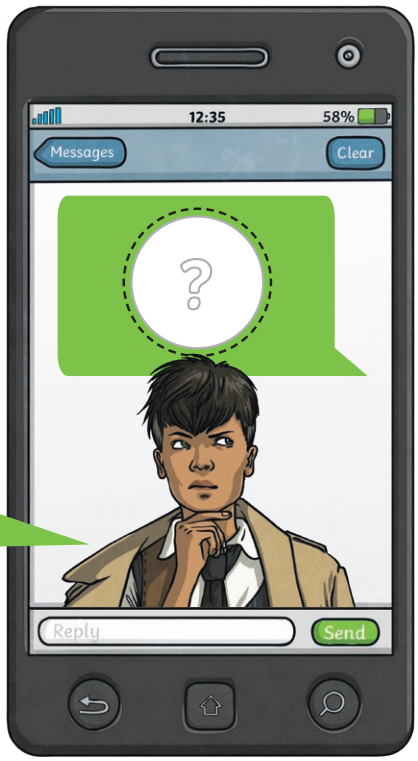

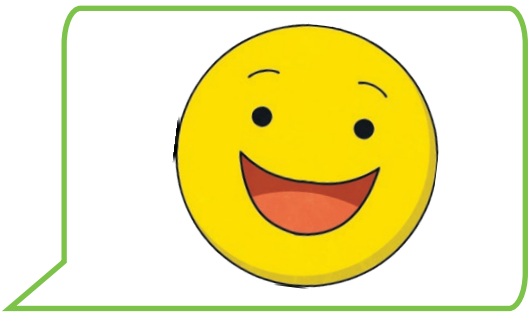

SPaG Problem-Solving Mystery Game

It's nearly Emoji Day and a catastrophe has occurred. All of the emojis have disappeared from everyone's mobile phones! Who would take all of the emojis just before Emoji Day? The culprit needs to be found and the emojis must be returned so that the celebrations can continue.

As the Detective Chief Inspector, it is your job to find out who stole the emojis. Your officers have taken down the names and descriptions of the 20 people who were working in the mobile phone factory last night.

There are also five top secret clues that have been left. To crack the case, you will need to solve each clue and check the information with the list of names.

Can you find the emojis in time? Good Luck!

visit twinkl.com

Worker's Name	Do They Wear Glasses?	Favourite Emoji	Type of Shoes	Favourite Snack	House Number
Archie Anger	yes	Poorly	trainers	chocolate	2
Barty Blithe	yes	Happy	smart shoes	biscuits	6
Briana Blue	no	Confused	smart shoes	chocolate	20
Carly Content	no	Angry	smart shoes	crisps	22
Constance Confused	no	Happy	trainers	crisps	7
Craig Cry	yes	Confused	smart shoes	chocolate	4
Frederick Fine	yes	Happy	trainers	biscuits	25
Gloria Glee	no	Poorly	smart shoes	biscuits	2
Geraint Grieve	yes	Poorly	trainers	crisps	28
Hayley Happy	no	Confused	smart shoes	chocolate	4
Jonty Joy	yes	Angry	smart shoes	chocolate	30
Meredith Merry	no	Poorly	trainers	crisps	32
Petr Peace	yes	Confused	smart shoes	biscuits	1
Penelope Pity	no	Angry	trainers	crisps	9
Roger Relaxed	yes	Angry	smart shoes	crisps	10
Sammy Sad	no	Happy	trainers	biscuits	19
Serena Serene	no	Happy	trainers	biscuits	11
Siobhan Sorrow	no	Confused	smart shoes	chocolate	5
Sean Surprise	yes	Confused	smart shoes	chocolate	10
Trevor Tense	yes	Confused	smart shoes	crisps	36

The culprit was:

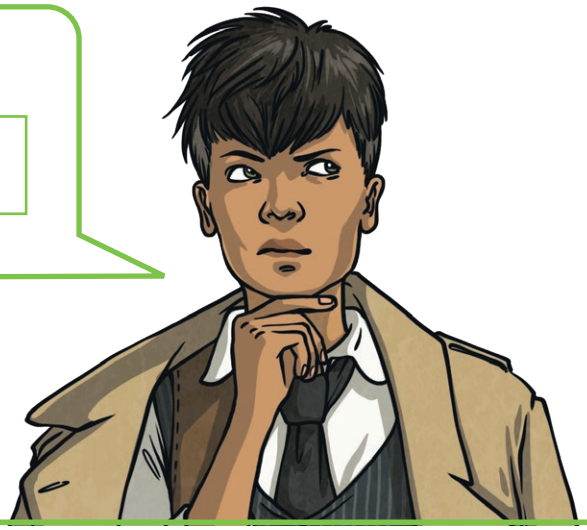

visit twinkl.com

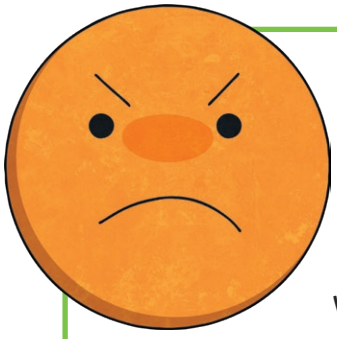

Clue 1: Formal or Informal Footprints?

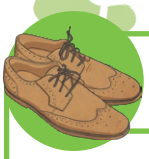

Decide whether each word or phrase in each footprint uses vocabulary typical of **formal** or **informal** writing and sort it under the correct pair of shoes.

Whichever pair of shoes has the most words or phrases will tell you the type of shoe print that was discovered outside the emoji room at the factory.

profession

immediately

job

chance

spectacles

enough

now

injustice

sufficient

give up

sacrifice

opportunity

Formal

_____

_____

_____

_____

_____

_____

_____

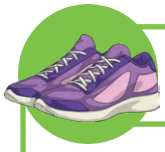

Informal

_____

_____

_____

_____

_____

_____

_____

If there are more **formal** words, the culprit wore **smart shoes**.
If there are more **informal** words, the culprit wore **trainers**.

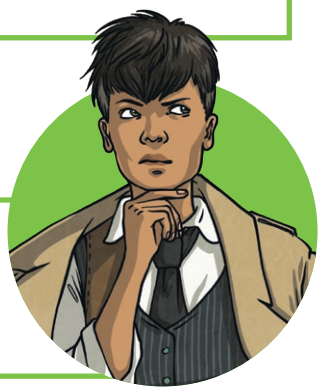

The culprit wore:

_____

visit twinkl.com

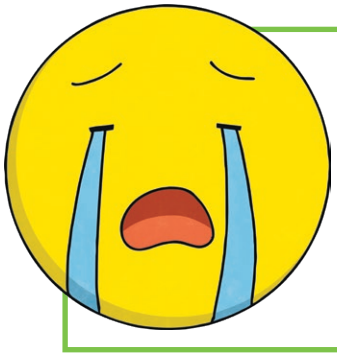

Clue 2: Silly Synonyms

The emoji factory is always trying to think of the next hit emoji idea so the room is filled with sticky notes covered with synonyms.

Find which emoji has the most synonyms and this will reveal the culprit's favourite emoji.

peaky	ecstatic	baffled	ailing	annoyed
muddled	irate	perplexed	furious	gleeful
bewildered	jovial	puzzled	unwell	overjoyed

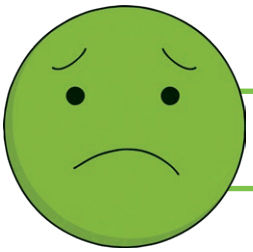

Poorly

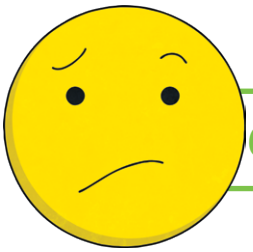

Confused

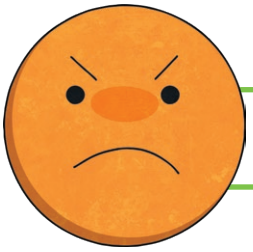

Angry

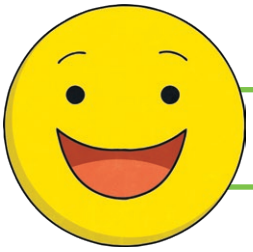

Happy

The emoji with the most synonyms is: _____

so this must be the worker's favourite emoji.

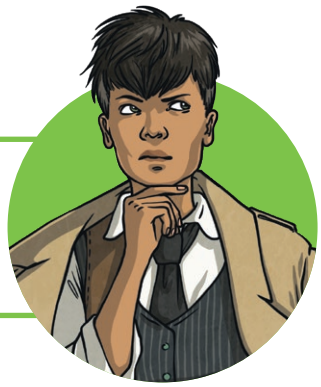

visit twinkl.com

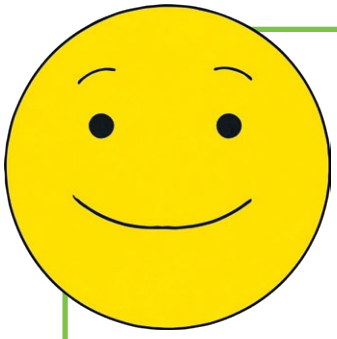

Clue 3: Prefix Packets

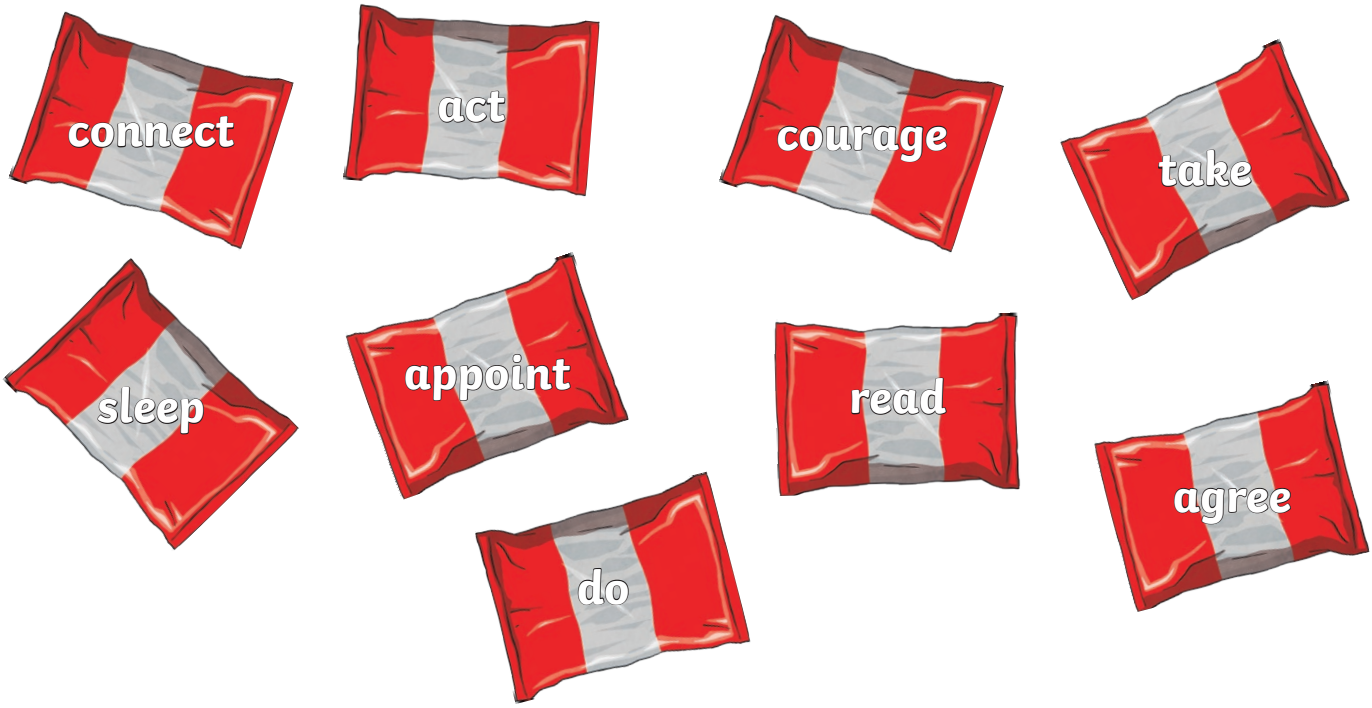

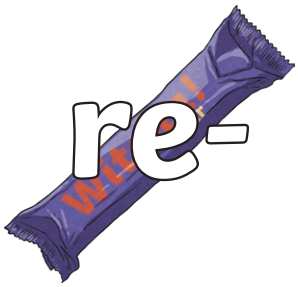

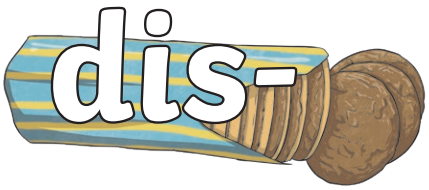

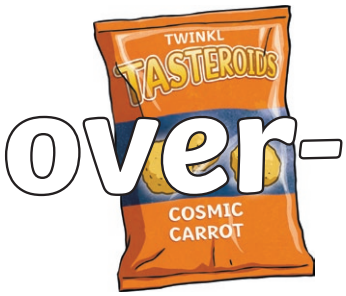

An empty snack packet was found outside the emoji room.
Match the words to the correct prefix to form a verb.

Some of the words can go with more than one prefix.
The prefix with the most words will reveal which packet was found and show the culprit's favourite snack.

The prefix with the most words is: _____

so the culprits favourite snack must be: _____

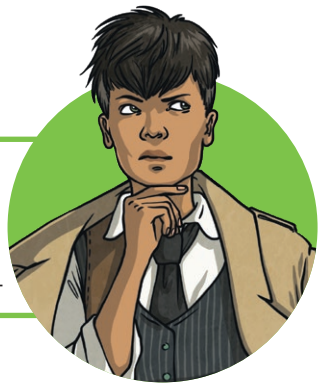

visit twinkl.com

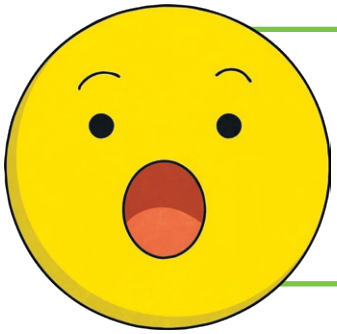

Clue 4: Eye-Spy the Culprit!

Find your way through this maze of statutory spelling words. By following the path (vertically or horizontally) of correctly spelt words, you will find out whether the culprit wears glasses or not.

Start

immediate	stumach	lightnning	imediate	comittee	disasterous	queeu
foreign	sugest	lesiure	equipp	muscle	indevidual	desprate
restaurant	bargin	orkward	mischevious	sinsere	discionary	familliar
recommend	persuade	programme	determined	especially	hindrance	develope
curiousity	acording	sacrifise	concence	contraversy	forty	explaination
communicate	system	yacht	shoulder	rhythm	equipment	embarass
variety	recoggnise	suficient	rhime	signiture	convinience	bruize
neighbour	frequently	correspond	cemetery	relevant	nuisence	marvelous
vegtable	proffession	consious	twelth	prejudice	anscient	phisycal
achieve	equipt	vehical	acompany	immature	symbol	average
pronunsiation	exagerate	garantee	secretery	identtity	neccessary	parliament
privilige	temperature	critisize	langwage	apparent	availible	excellent
thorough 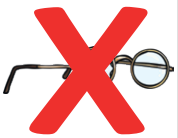		harass 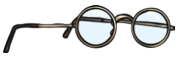		community 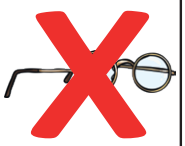		occupy 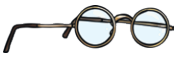

The culprit _____ **glasses.**

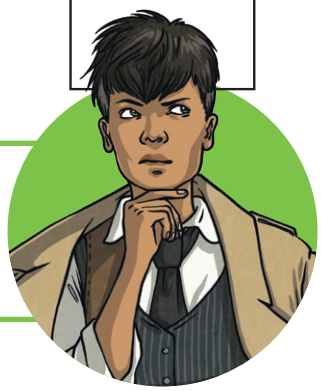

visit twinkl.com

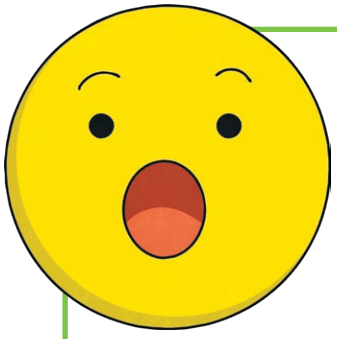

Clue 5: Terrible Texting

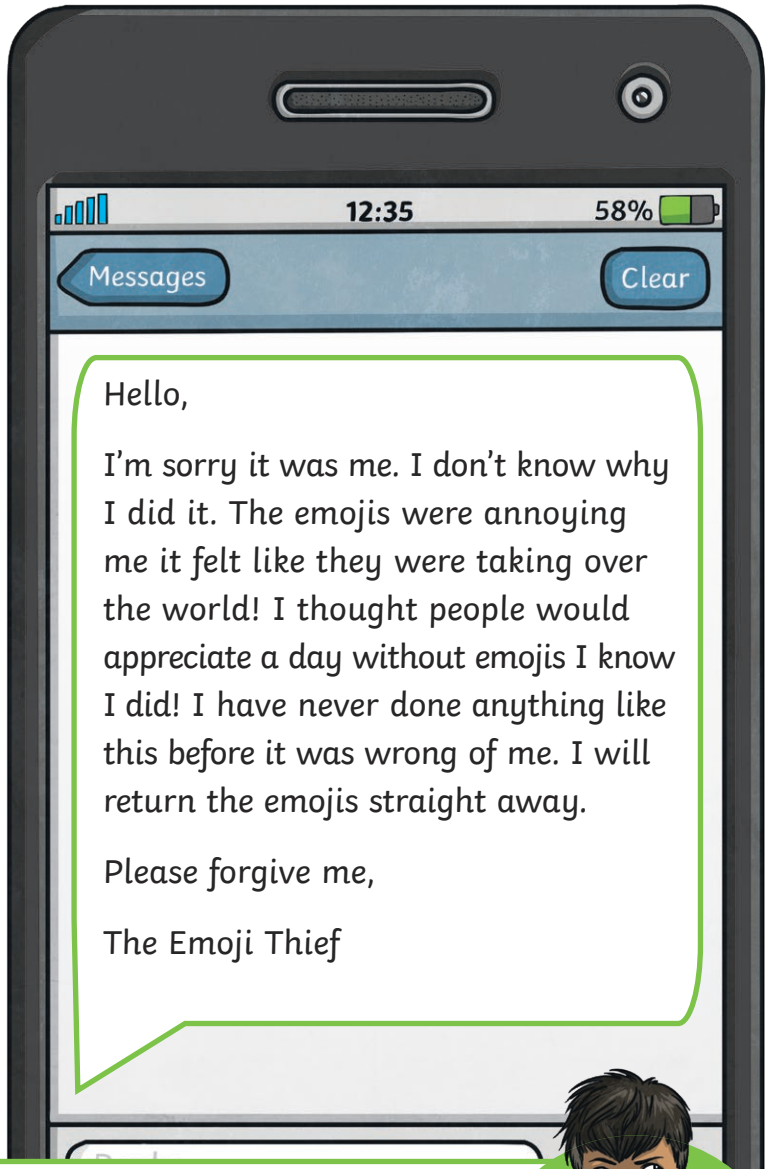

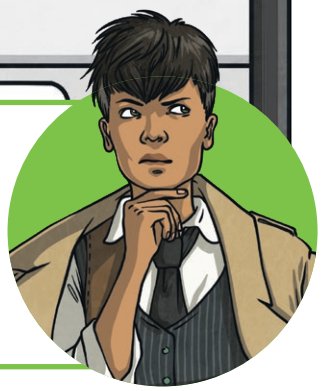

The factory owner has been sent a text message from the worker who deleted the emojis! The thief has made lots of mistakes and missed the punctuation to mark the boundaries between independent clauses (semi-colons, colons or dashes).

Circle the mistakes and then write the corrections below. The number of errors will show the house number of the culprit.

Corrections:

There are _____ missing boundaries between independent clauses, so the thief's house number is _____.

visit twinkl.com